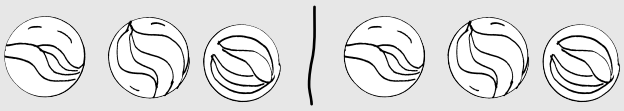

6 = 3 + 3

Finde die passende Rechenaufgabe.

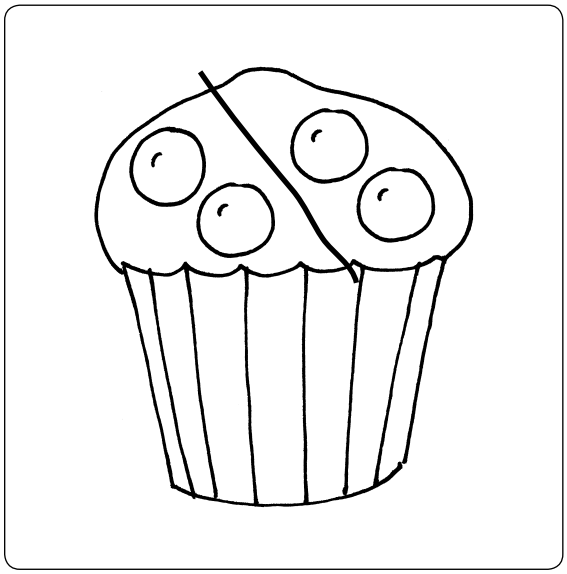

☐ = ☐ + ☐

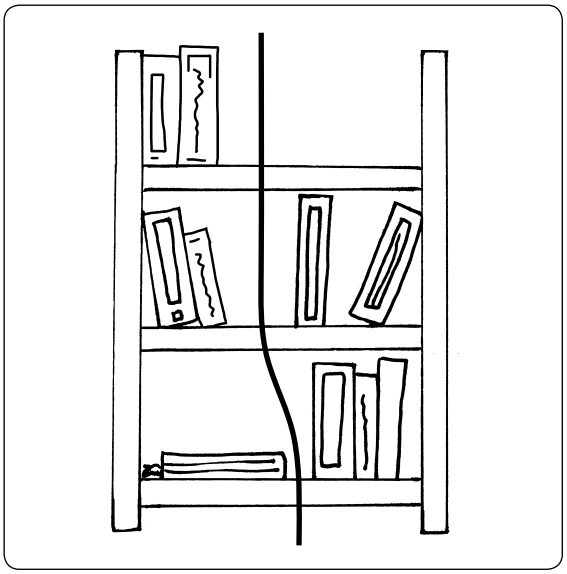

☐ = ☐ + ☐

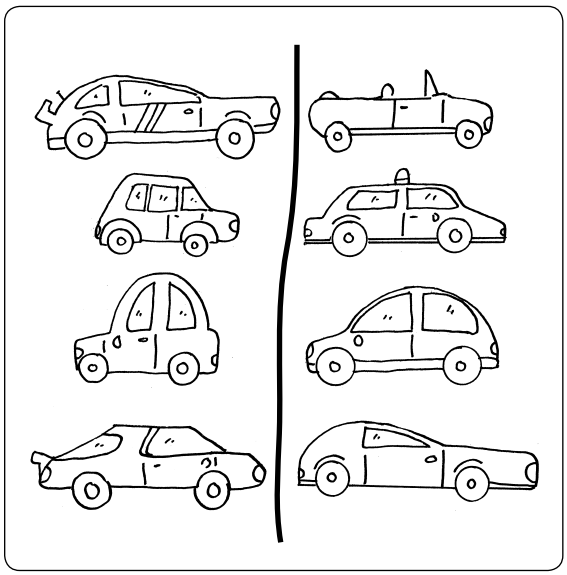

☐ = ☐ + ☐

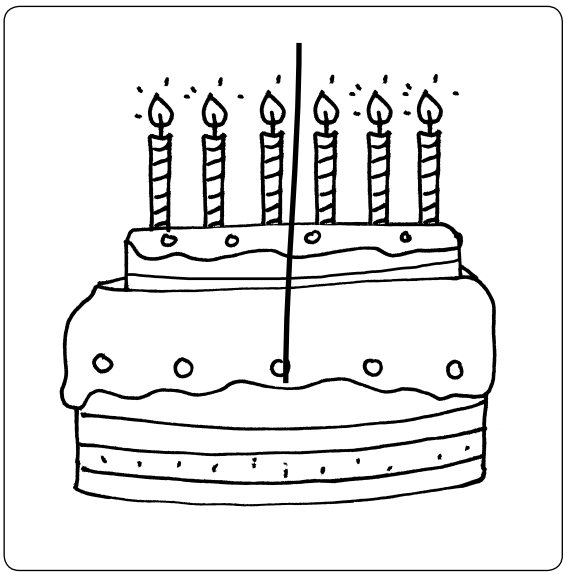

☐ = ☐ + ☐

© AOL-Verlag

Findest du die passende Rechenaufgabe?

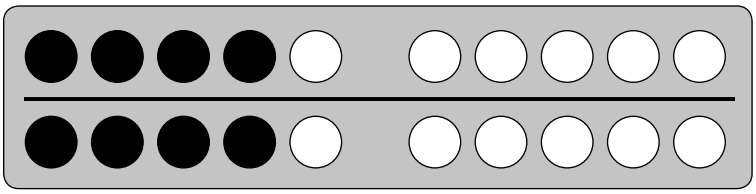

8 = 4 + 4

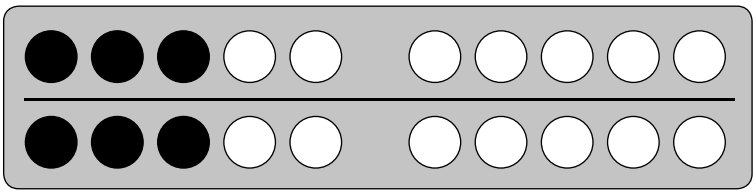

= +

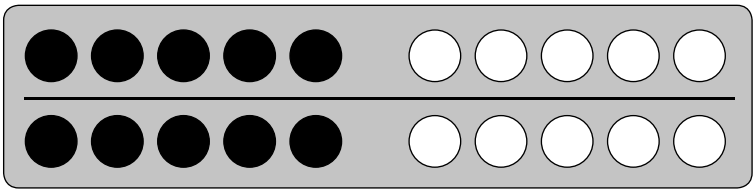

= +

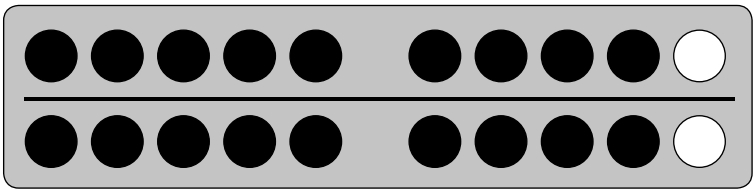

= +

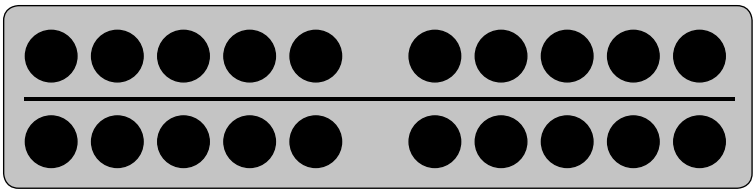

= +

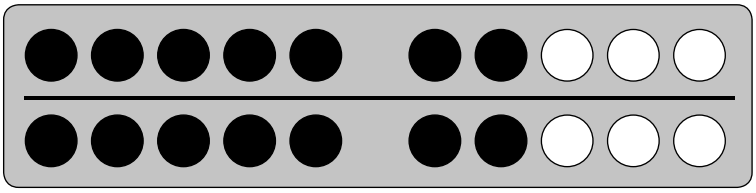

= +

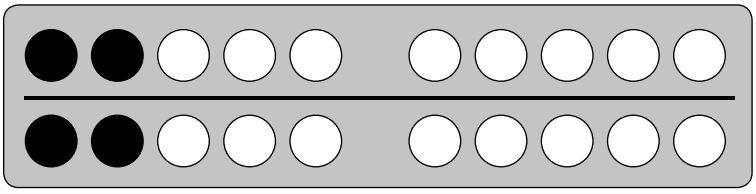

= +

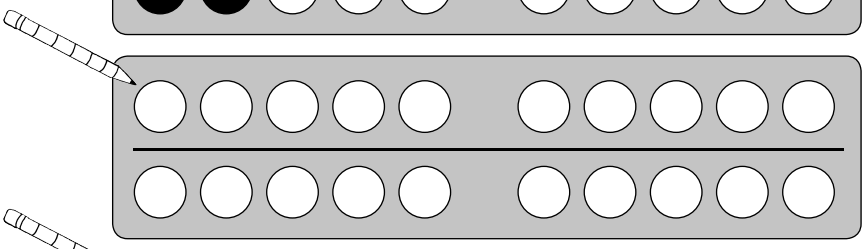

= +

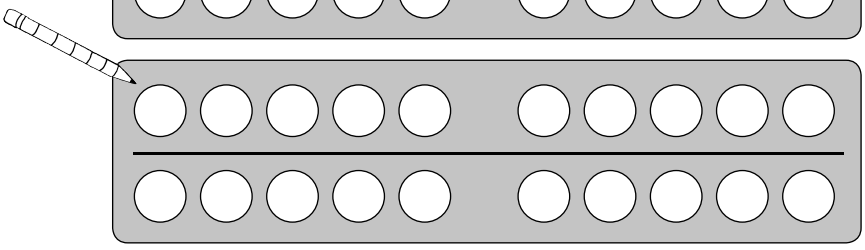

= +

© AOL-Verlag

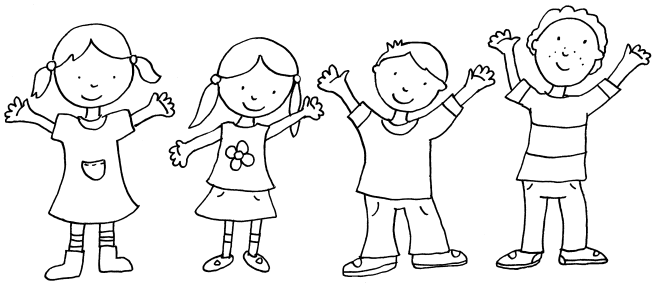

Immer die Hälfte.
Kannst du die Tabelle ausfüllen?

	2	12	4	16	20	10	6	14	18	8
	1									

Zahl	4	20	6	12	2	14	8	16	10	18
die Hälfte	2									

© AOL-Verlag